Elements, Compounds, and Mixtures

Classify each of the pictures below by placing the correct label in the blanks below:

A= Element
B= Compound
C= Mixture of elements
D= Mixture of compounds
E= Mixture of elements and compounds

Each circle represents an atom and each different color represents a different kind of atom. If two atoms are touching then they are bonded together.

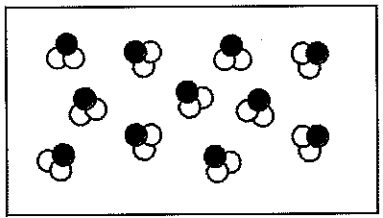

1) B

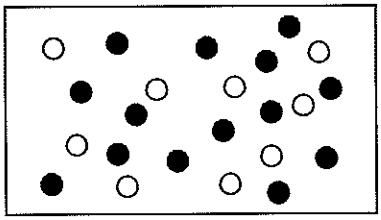

2) C

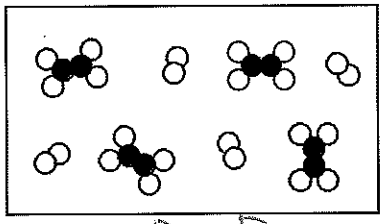

3) D or E

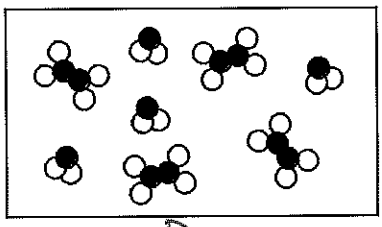

4) D

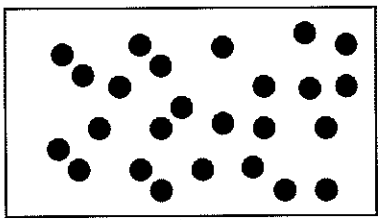

5) A

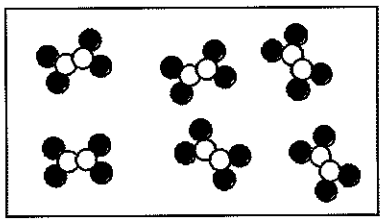

6) B

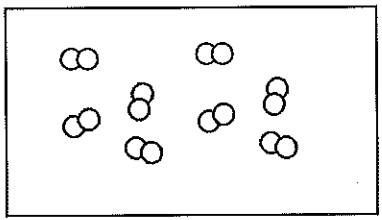

7) B or A

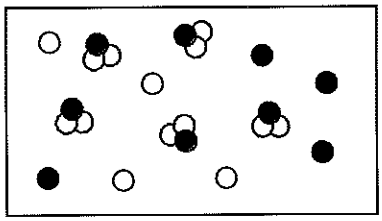

8) E

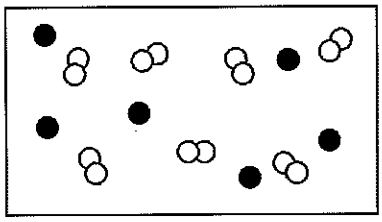

9) E or C

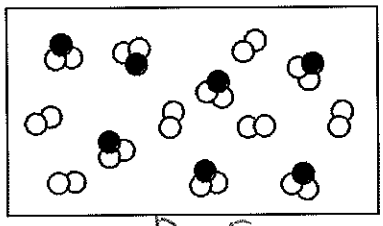

10) D or E

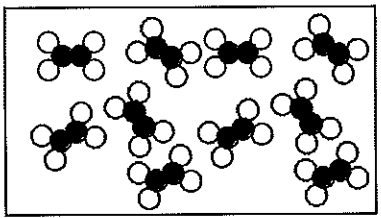

11) B

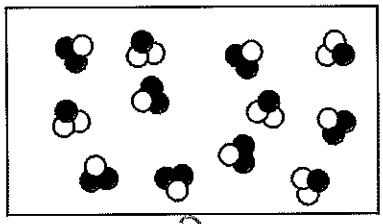

12) D

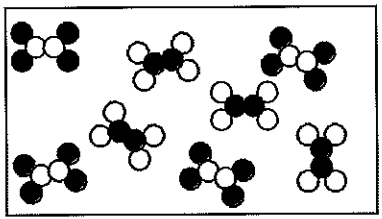

13) D

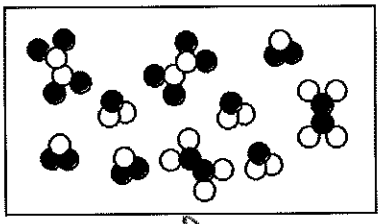

14) D

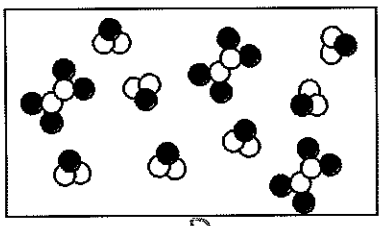

15) D